Ejercicios de teoría

NOMBRE_____

1.- Clasifica e invierte estos intervalos:

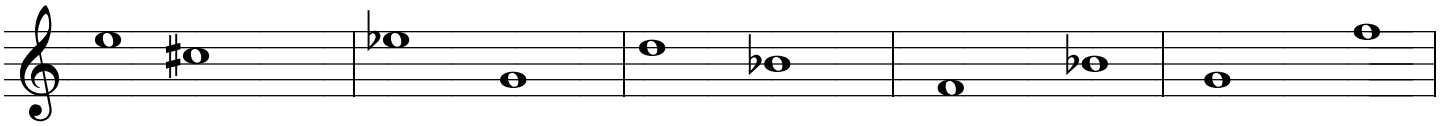

_____

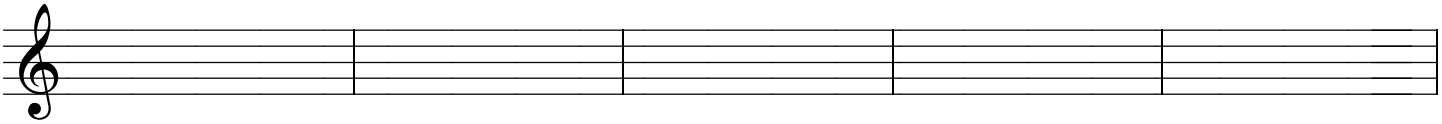

_____

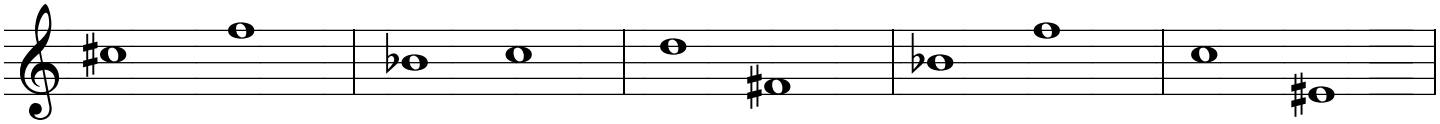

_____

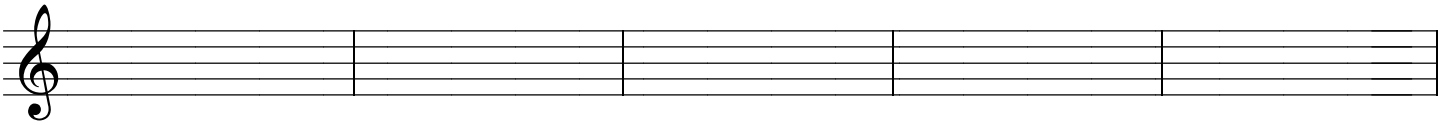

_____

2- Dibuja las armaduras de estas tonalidades:

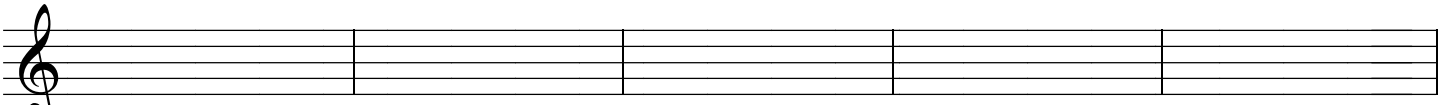

Si b Mayor | Si menor | Si b menor | La Mayor | La b Mayor

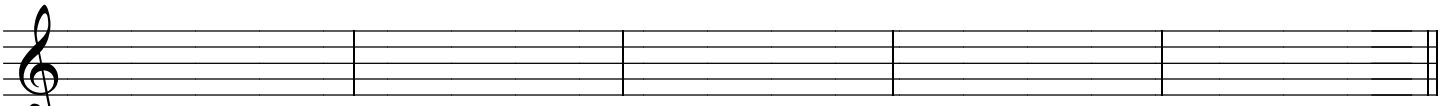

La menor | La b menor | La # menor | Sol Mayor | Sol menor

3-

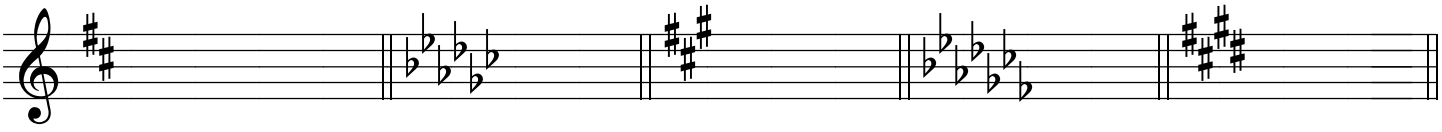

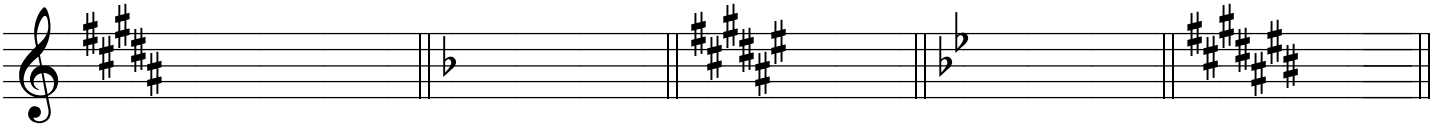

A qué tonalidades corresponden estas armaduras:

_____

_____

_____

_____

4- Dibuja las escalas siguientes, poniendo las alteraciones de la armadura en las notas correspondientes. Indica la Tónica (T), la Dominante (D) y la Subdominante (SD).

Sol menor armónica

Sol # menor dórica

Sol b Mayor.

Fa menor melódica

Fa Mayor.

Fa # menor natural

Fa # Mayor

Mi Mayor

5.- Dibuja la tónica, subdominante, dominante y sensible de:

Re M. Mi b M. Sol M Si m Fa m.

T SD D S T SD D S T SD D S T SD D S T SD D

6.-

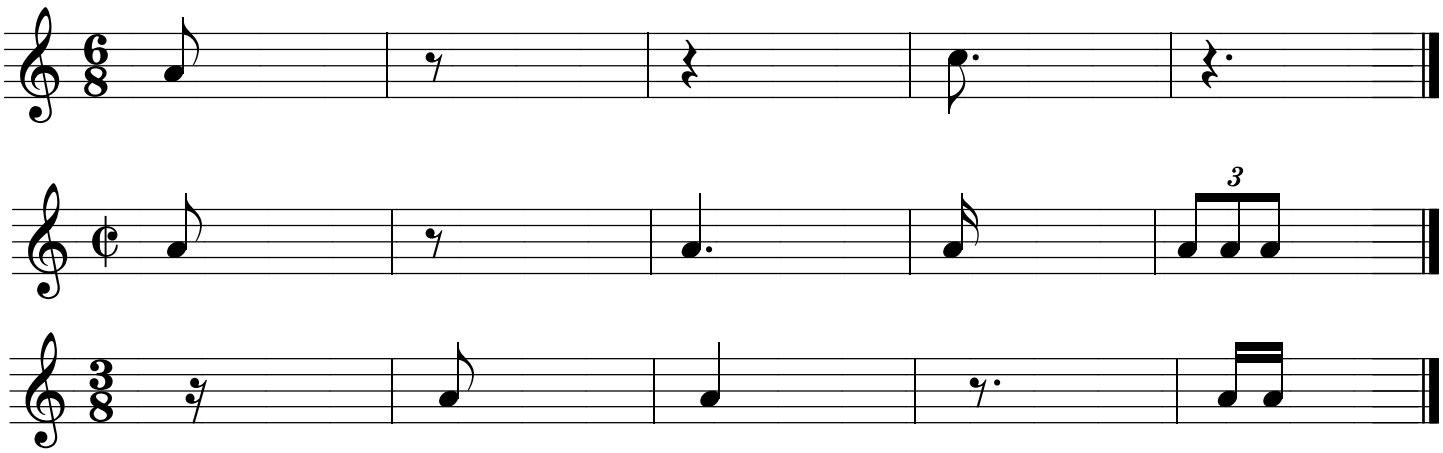

Completa estos compases con figuras y silencios: