Teoría 2º E.E.

NOMBRE _____ 3

1- Clasifica e invierte estos intervalos:

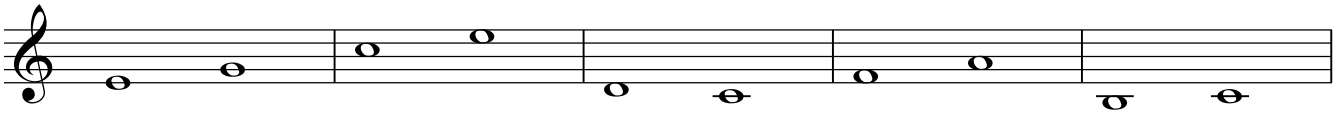

_____

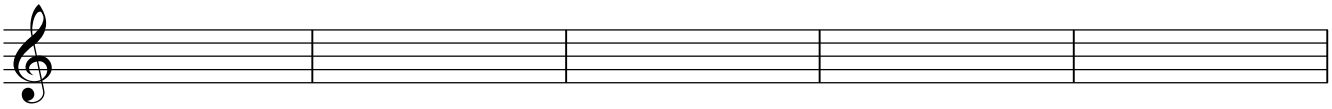

_____

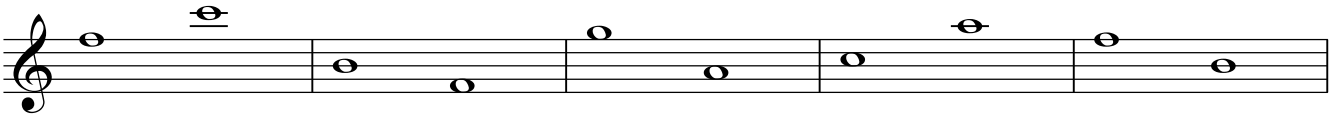

_____

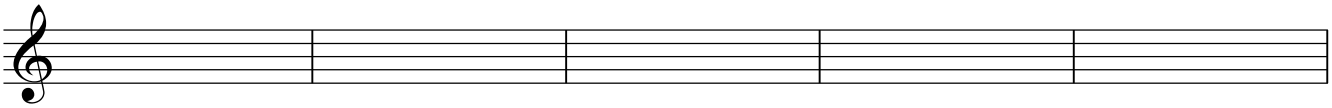

_____

2.- Dibuja estas escalas, señala los semitonos, la Tónica(T) y la Dominante (D)

Do Mayor La menor

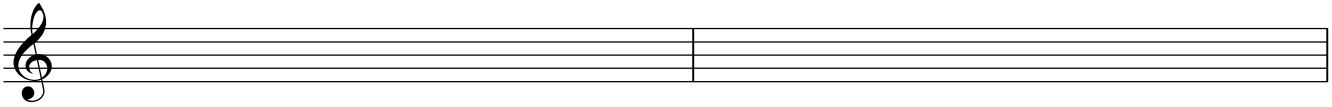

Sol Mayor Mi menor

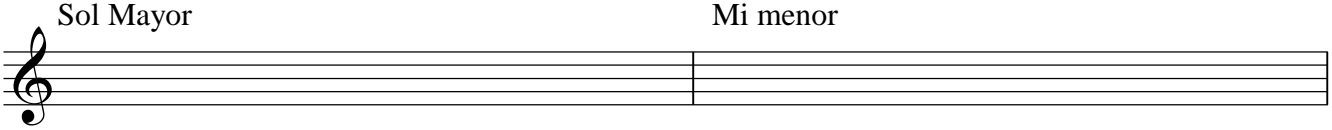

Fa Mayor Re menor

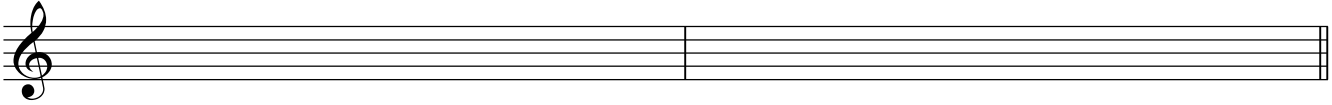

3.-

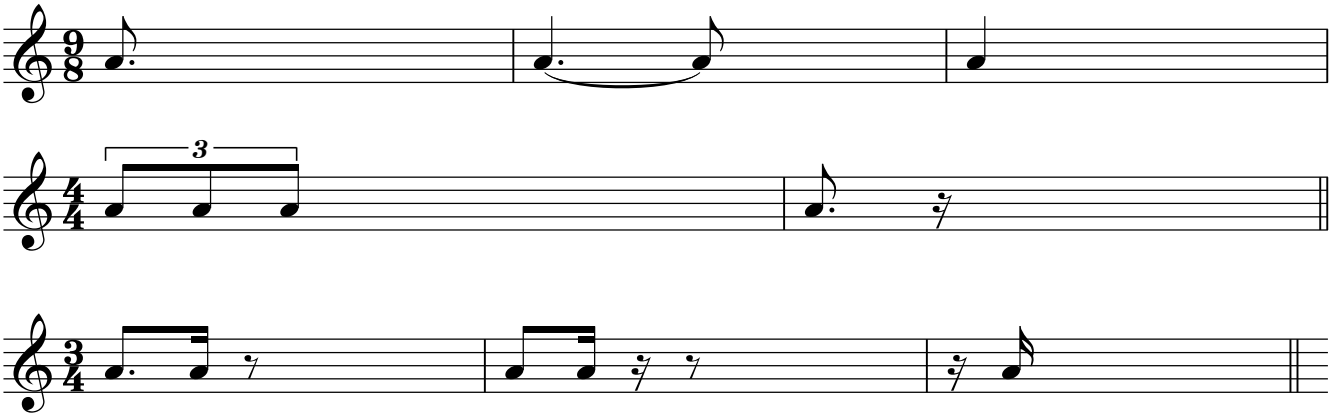

Completa estos compases con figuras y silencios:

4.-

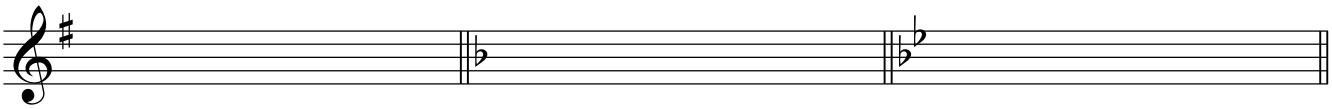

Escribe las tonalidades a las que corresponden estas armaduras:

Mayor: _____

menor: _____

5.-

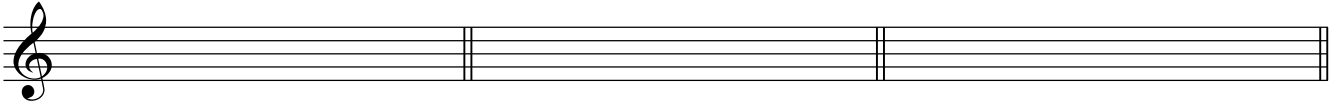

Dibuja las armaduras a las que corresponden estas tonalidades:

Re Mayor Sol menor Mi menor

6.- Nombra estas notas en clave de Fa en 4ª línea:

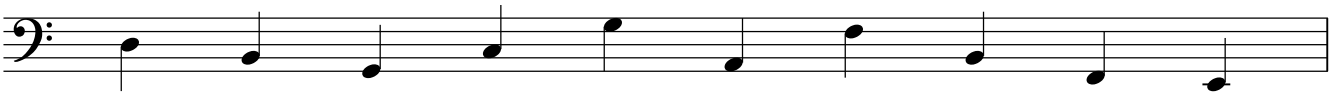

_____

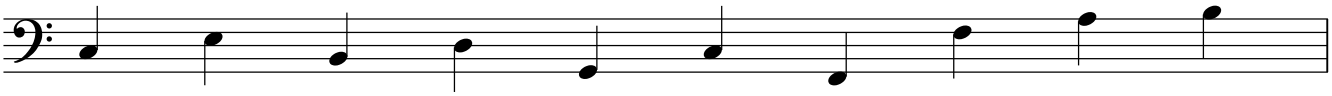

_____

Copyright © Ana Madorrán 2014